Mrówki

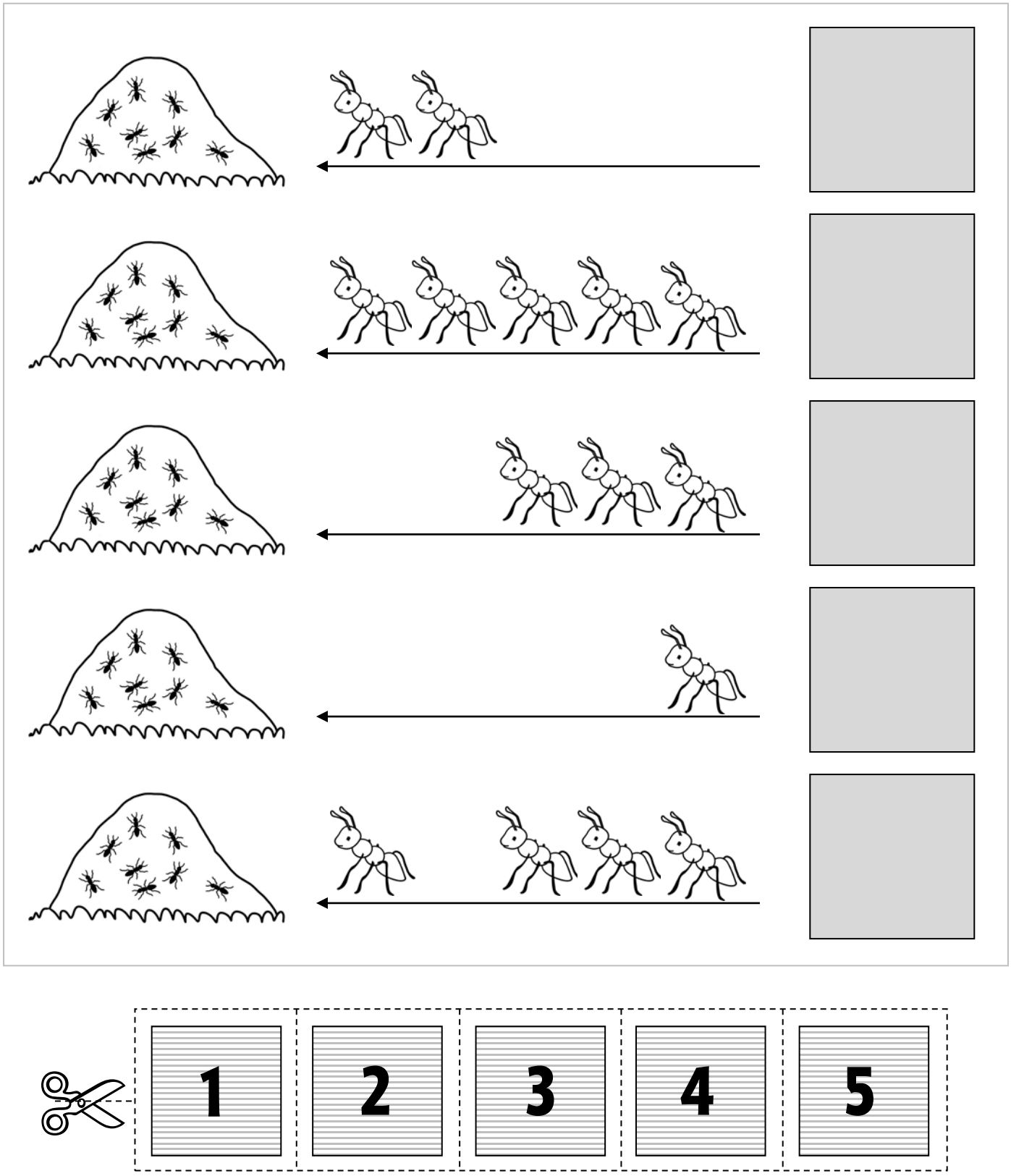

Policz, ile mrówek idzie do każdego mrowiska,
i wklej właściwe liczby w szare okienka.

Copyright©SuperKid.pl